MISSING NUMBERS

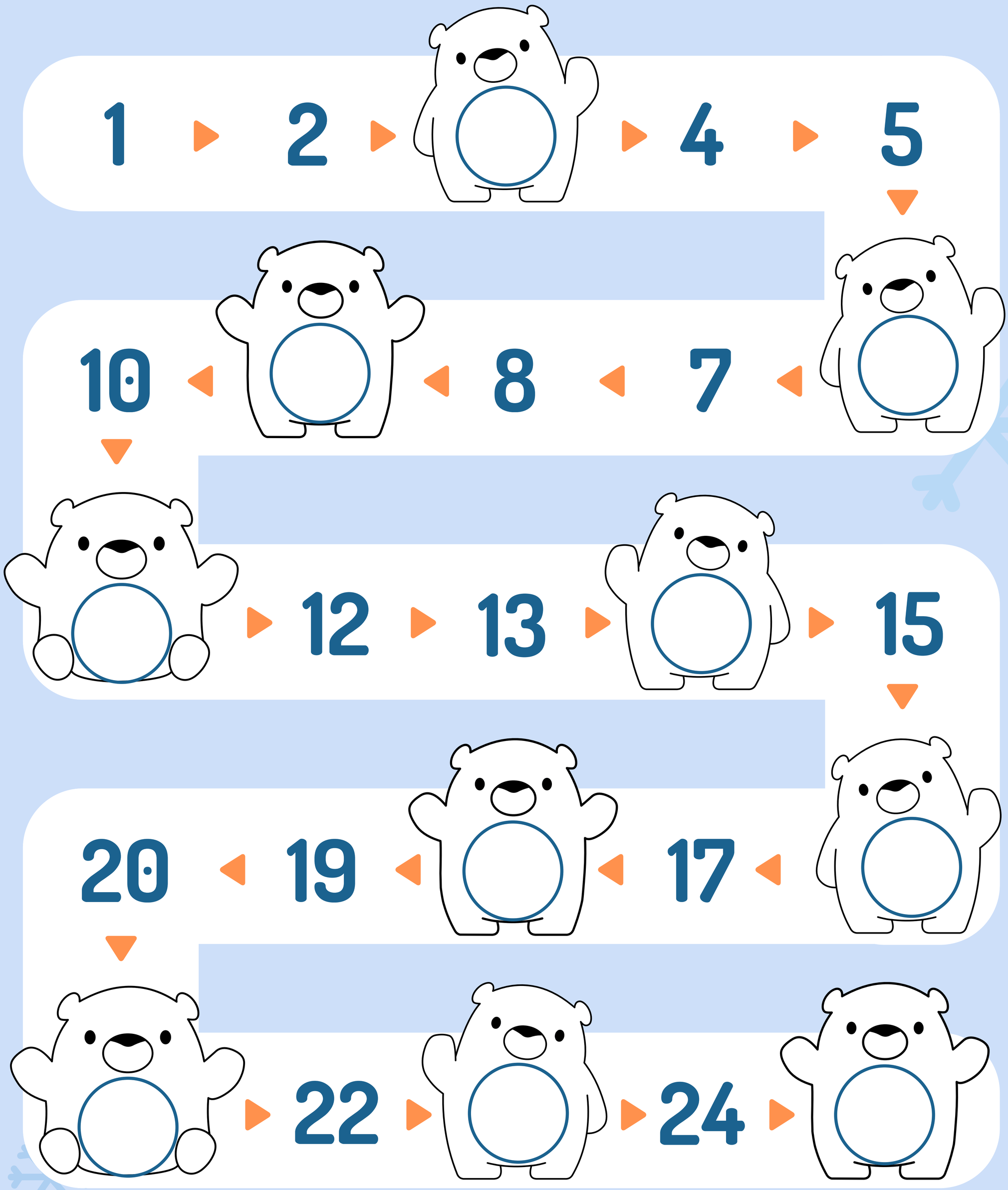

Write the missing numbers in the blanks.